Practice Reading the Gauge

Teacher's Guide

When reading the CoCoRaHS Rain Gauge, the inner cylinder has markings to the nearest 1/100th of an inch, with a total capacity of 1 inch. While looking at the cylinder, notice the numbers: .1, .2, .3, etc…

Note: these numbers are in TENTHS of an inch

Therefore, halfway up the tube, .5 is equal to ½ inch.

Can you find ¾ of an inch? (.75)
How about 2/3 of an inch? (.67)

Important Points:

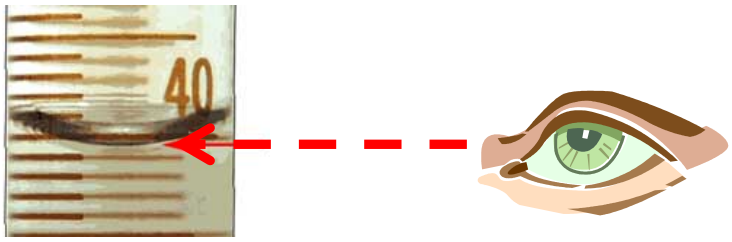

When measuring liquid in a cylindrical container, you will notice a curved surface at the top of the liquid--This is called a meniscus. **For an accurate reading, follow the bottom line of the meniscus for your measurement.**

The Meniscus

It is also important to view the gauge at a straight-on eye level.

*Note, if you are using perfectly clean water and a clean inner tube, you may not see a meniscus at all. You may need to wait until you have rain water to be able to see the meniscus. **

Practice using the attached worksheet

CoCoRaHS For Schools
www.cocorahs.org
e-mail: education@cocorahs.org

Name: _____ **Score:** _____

Read the rain gauge to the nearest 1/100th of an inch

(Remember to read from the **BOTTOM** of the meniscus)

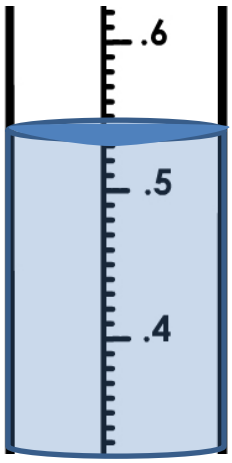

_____

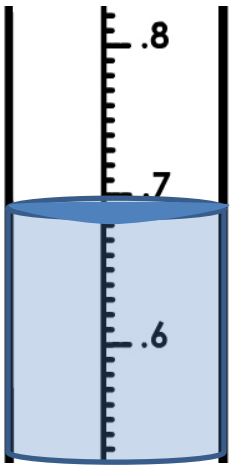

_____

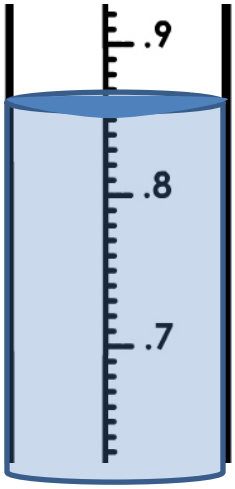

_____

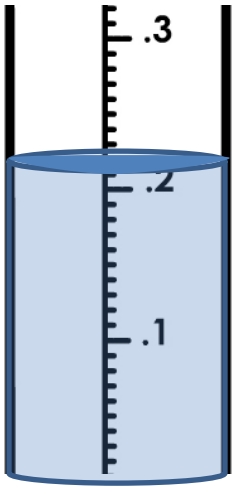

_____

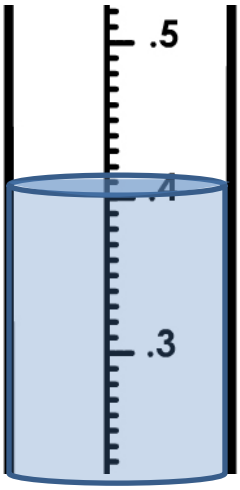

_____

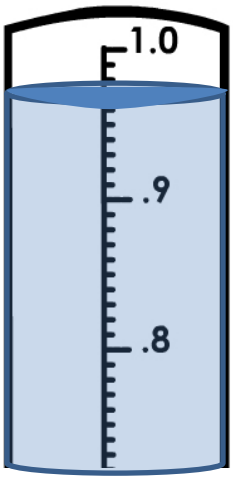

_____

CoCoRaHS For Schools
www.cocorahs.org
e-mail: education@cocorahs.org

Answer Key

Read the rain gauge to the nearest 1/100th of an inch

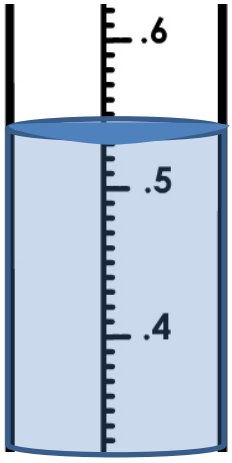

____.53____

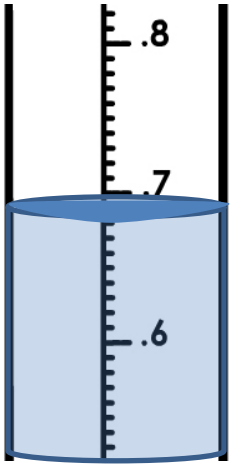

____.68____

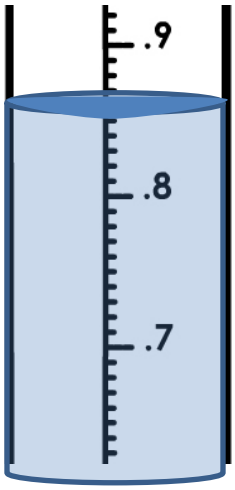

____.85____

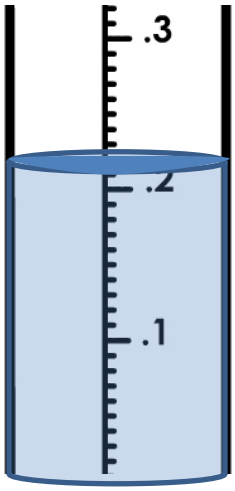

____.21____

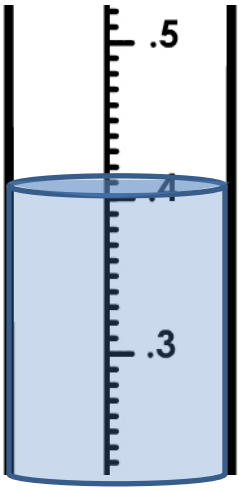

____.40____

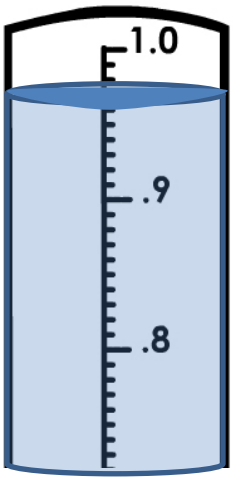

____.96____

CoCoRaHS For Schools
www.cocorahs.org
e-mail: education@cocorahs.org